Wednesday 23rd April
Maths Intervention

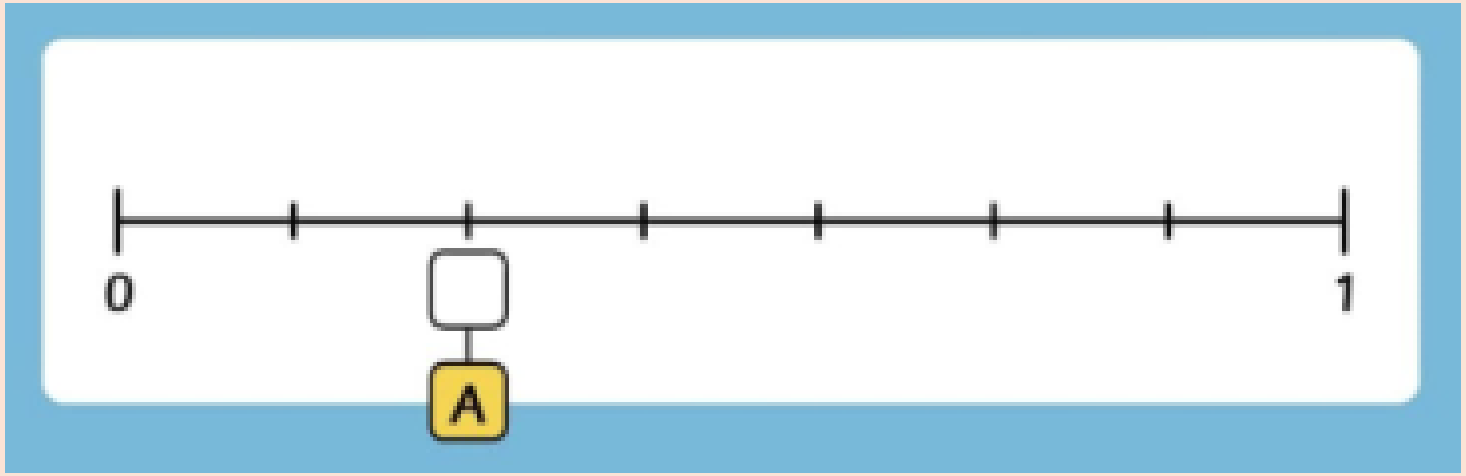

What fraction goes in box A?

Wednesday 23rd April
Maths Intervention

If the large square is the whole, write down the decimal represented by the shaded squares.

a)

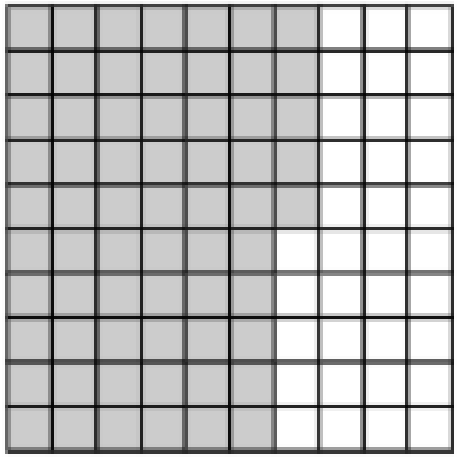

b)

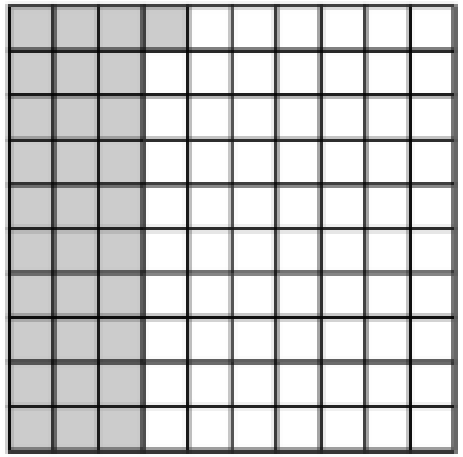

c)

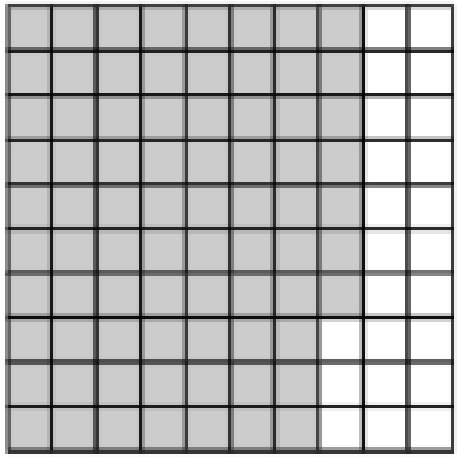

Find the missing value in each bar model.

a)

19	
15	?

b)

11	
?	6

c)

?	
9	4

Wednesday 23rd April
Maths Intervention

Complete these addition pyramids.

a)

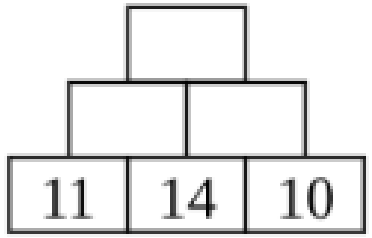

b)

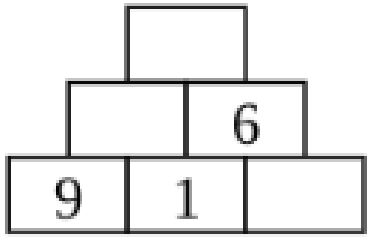

c)

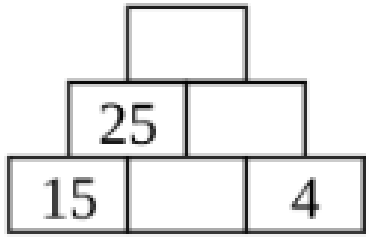

Complete these addition pyramids.

a)

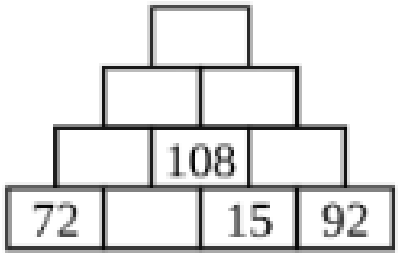

b)

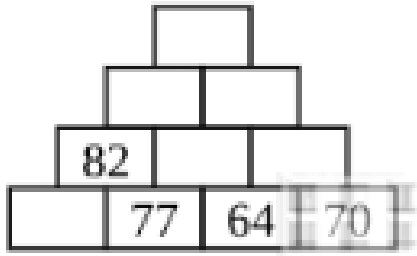

c)

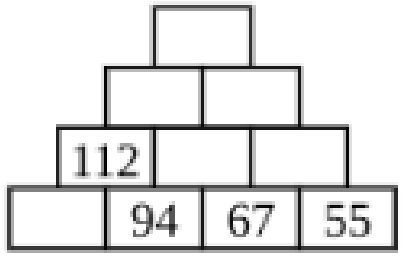

10 min SATS Buster

Wednesday 23rd April

TBAT: use taught spelling strategies.

on whiteboards

Think of a definition of the word 'weight'. You must include the word 'mass' in your answer.

Think of a definition of the word 'vein'. You must include the word 'blood' in your answer.

What are the other homophones that could be written for the words on the board?

Wednesday 23rd April

TBAT: use taught spelling strategies.

on whiteboards

11. The tiger stalked its _____ through the jungle.

12. Compared with _____ years, the team did well.

13. My _____ Ryan has red hair.

14. My brother has a _____ for music.

15. Jasmine's _____ expression showed how happy she felt.

16. The children needed _____ rucksacks for the visit.

17. I needed to fill in my _____ on the form.

18. My mum painted the _____ blue.

19. There is a great _____ in accents across Britain.

20. The mother swan _____ guarded her nest.

Write the other homophone for spelling number 11.

Times Tables

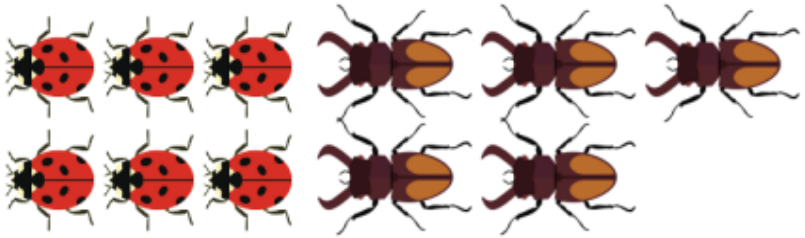

Tick the correct statements about the representation below.

A. For every 5 beetles, there are 6 ladybirds. ☐

B. If there are 15 beetles, there will be 18 ladybirds. ☐

C. If there are 30 ladybirds, there will be 55 insects in total. ☐

D. If there are 44 insects in total, 22 of them will be beetles. ☐

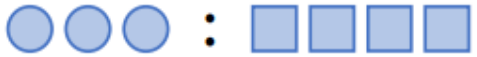

Two numbers are in the ratio 3 : 4.

One of the numbers is 36.

There are two possible values for the other number.

Write the two possible values in the boxes below.

☐

☐

23.04.25

TBAT: revise solving problems involving rate and proportion.

3 in 3

1. 20% x 350 =

2. 34.567 - 4.9 =

3. 5/6 x 2/3 =

Challenge - Write down all the possible **prime numbers** which could make this statement true.

$$24 + \boxed{} < 36$$

23.04.25

TBAT: revise solving problems involving rate and proportion.

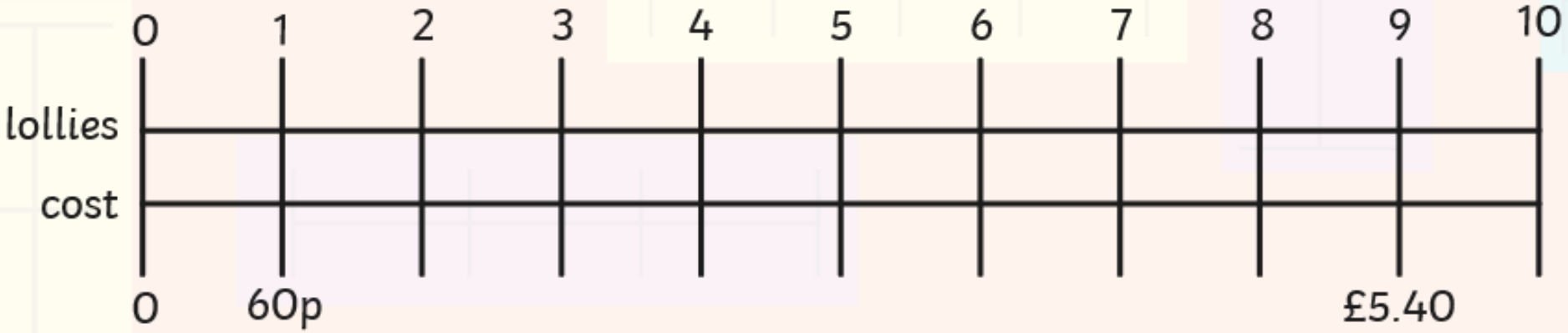

One lolly costs 60p. Complete the double number line.

How much do 6 lollies cost?

How much do 10 lollies cost?

How many lollies can you buy for £4.80?

23.04.25

TBAT: revise solving problems involving rate and proportion.

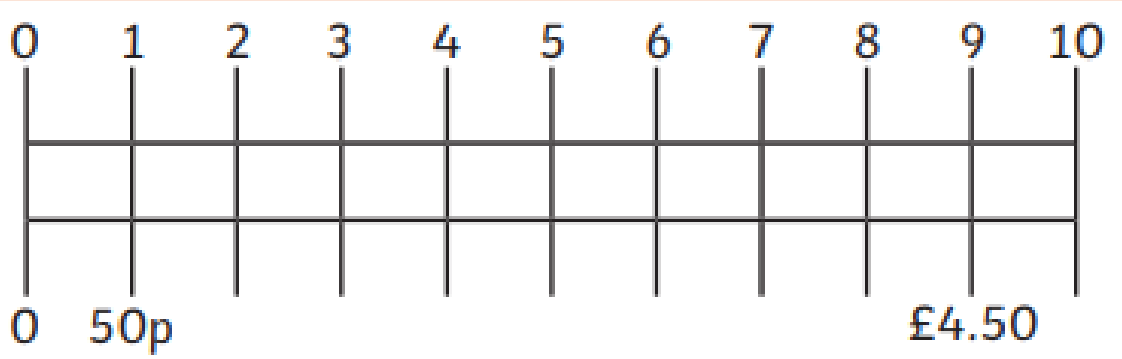

One ice cream costs 50p.

How much do 4 ice creams cost?

How much do 10 ice creams cost?

Challenge - How many ice creams can you buy for £2.50?

23.04.25

TBAT: revise solving problems involving rate and proportion.

A joint of beef must be cooked for 40 minutes for every 1kg.

Work out how long it will take to cook beef with a mass of:

a) 3kg

b) 5kg

c) 8kg

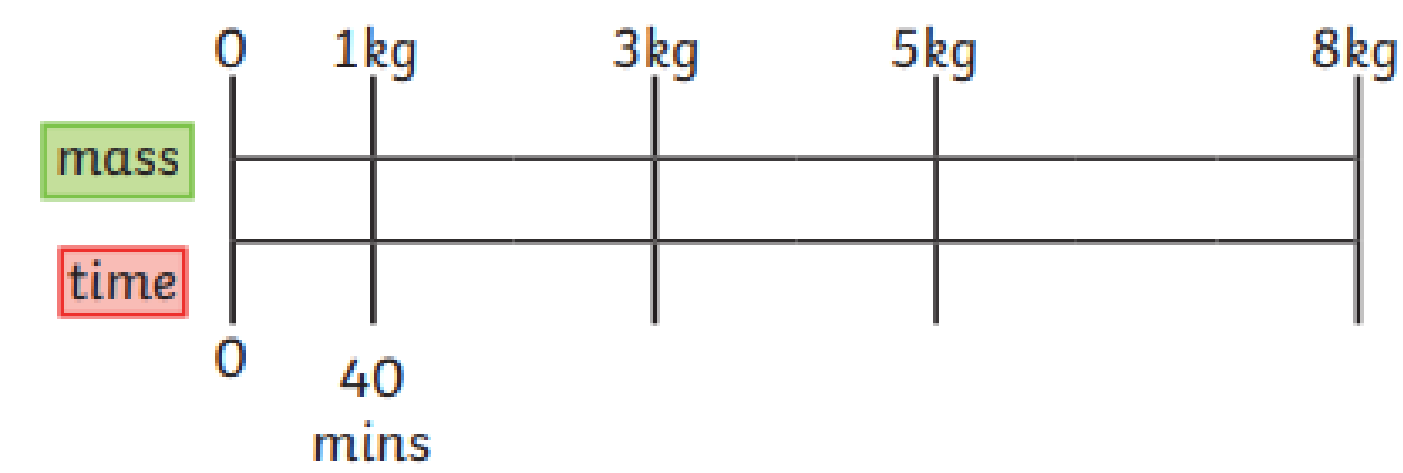

Challenge -

How many minutes it would take to cook beef weighing the following:

d) 10kg e) 25kg f) 30kg

23.04.25

TBAT: revise solving problems involving rate and proportion.

1)

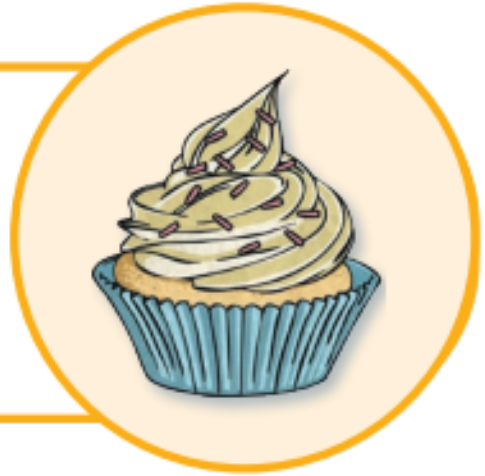

Emily is making cupcakes using this recipe.

Cupcakes (Serves 10)

100g butter	2 eggs
150g caster sugar	200g self-raising flour

a) Write the quantity of each ingredient that Emily will need to make 20 cupcakes.

butter ☐ eggs ☐ self-raising flour ☐ caster sugar ☐

b) How much of each ingredient will she need to make 5 cupcakes?

butter ☐ eggs ☐ self-raising flour ☐ caster sugar ☐

23.04.25

TBAT: revise solving problems involving rate and proportion.

Partner discussion -

The stationery shop sells glue sticks at £2.96 for four How much would it cost to buy 20 glue sticks?

Emily wants to buy two friendship bracelets.

Brilliant Bracelets	Jewellery For You
7 bracelets cost £7.70	9 bracelets cost £8.10

Which shop should she buy the bracelets from to get the best price per bracelet? Explain your reasoning.

23.04.25

TBAT: revise solving problems involving rate and proportion.

A joint of beef must be cooked for 30 minutes for every 1kg.

Work out how long would it take to cook beef with a mass of:

1. 2 kg ?
2. 6 kg ?
3. 10 kg ?
4. 3.5 kg ?
5. 8.1 kg ?

Reasoning

Abi wants to buy two friendship bracelets
She compares the prices in two shops.

Brilliant Bracelets	Jewellery For You
6 bracelets cost £6.24	8 bracelets cost £7.60

a) Which shop should she buy the bracelets from to get the best price per bracelet? Explain your reasoning.

b) How much would the two bracelets cost?

Challenge

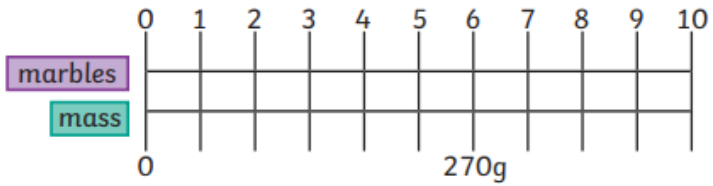

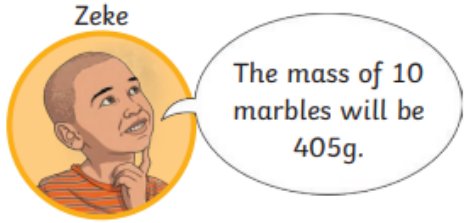

The mass of six marbles is 270g.

Do you agree with Zeke? Prove it!

Mastery Challenge

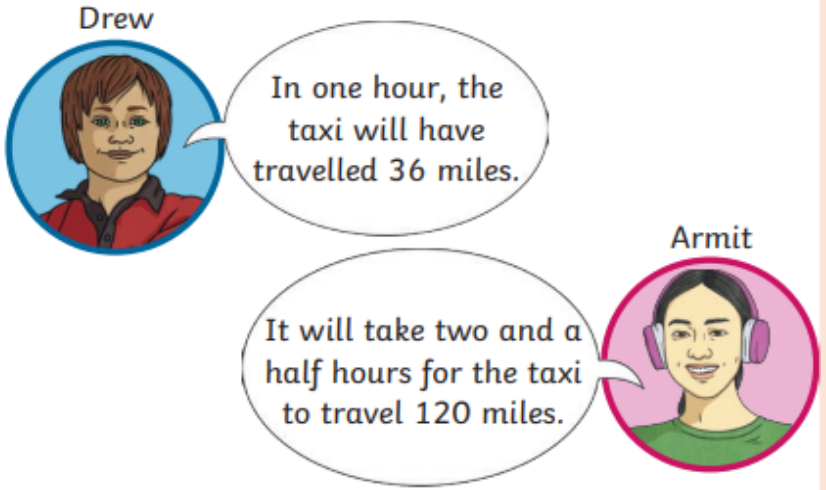

A taxi travels at a constant speed. It travels 12 miles in 15 minutes.

Do you agree with the children's statements? Explain your answer.

Mastery with Greater Depth

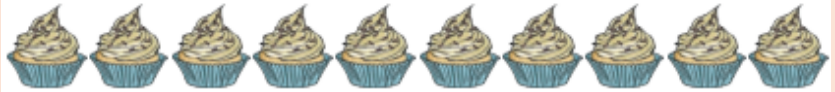

It costs a bakery £3 to make 10 cupcakes.

They are sold in boxes of 200 for £75 per box and in boxes of 300 for £110 per box.

a) Which boxes make the most profit?

b) What is the difference in the amount of profit made between each of the boxes?

Wednesday 23rd April

TBAT: use emotive language within a piece of writing.

Rewrite this sentence in the **active voice**.

The last ticket was bought by Susan.

_____

Circle the **modal verb** in this sentence.

Susan knew she should get out of bed to complete her morning jog.

Complete the table with the **singular** and **plural nouns**.

one	two
sheep	
	elves
child	

What is the rule when changing a noun that ends in 'f' or 'fe' to plural?

I.E. knife -> knives.

Wednesday 23rd April

TBAT: use emotive language within a piece of writing.

Whiteboards

Write your introductory sentences. You must include commas in a list and the phrase 'I'm sorry I haven't ....'

Write your introductory sentences. You must include a question (punctuated correctly) and the phrase 'I last wrote in here ....'

How could you include a semi-colon in your introduction?

Wednesday 23rd April

TBAT: use emotive language within a piece of writing.

Are there any mistakes here?

OMG today was SO awesome I dont even know where to start!!! I wake up late but somehow still made it to school on time (thanks Mom for the toast in the car). When I got there, my best friend Mia was waiting with a HUGE smile and she told me we were doing a suprise science experiment with slime in class? I thought it was going to be a boring worksheet day-but NOPE!

Why has slang/abbreviations been used above?

Wednesday 23rd April

TBAT: use emotive language within a piece of writing.

WTS Criteria:

- Capital letters for proper nouns
- Full stops
- Finger spaces
- Legible writing
- Y3/4 words
- Formal vocabulary

EXS Criteria:

- Informal language
- Parenthesis or relative clause
- 2 of the Year 5 /6 spelling words spelt correctly
- Chronological order
- First person
- Past tense
- **Joined handwriting**

GDS Criteria:

- 5 of the Year 5/6 words spelt correctly
- Ambitious vocabulary
- Emotive language
- Rhetorical question
- Parenthesis (range)
- Range of punctuation () - ;

Challenge – can you include a piece of parenthesis, semi-colon and a hyphenated word in your work?

Wednesday 23rd April

TBAT: use emotive language within a piece of writing.

Diary Entries

Word Bank

appalled	flabbergasted	outraged
astonished	frustrated	repulsed
content	heartbroken	shattered
delighted	infuriated	speechless
devastated	jubilant	thrilled
elated	mellow	uneasy
exasperated	miserable	

Does your diary entry include...	
the date and/or time that the entry was written?	
writing in the first person?	
writing in past tense for main events?	
events written in chronological order?	
personal emotions and feelings?	
paragraphs (including an introduction and conclusion) to organise your writing?	
an informal style of writing?	
time conjunctions and adverbials?	

Introductions

- **At last, I have been able to...**
- Dear diary...
- **It's been a while since I last wrote in here.**
- I'm not sure where to begin.
- **Today, I received the best news.**
- What a brilliant day it has been!
- **You will never believe what has happened!**

Adverbials of Frequency

firstly
frequently
lastly
occasionally
often
rarely
sometimes

Adverbials of Time

after that
following this
last week
meanwhile
only yesterday
straight away
this morning

Adverbials of Manner

as slow as possible
as quick as a flash
cautiously
stupidly
with hope in my heart
without hesitation
without thinking

Adverbials of Place

along the lane
around here
back at school
beyond the wall
here in this room
inside the house
over the street

Time Conjunctions

after
as soon as possible
at precisely
before
beforehand
finally
immediately
in the beginning
in the end
just at that moment
just then
later
next
several months later
suddenly
when
while
without warning

23.04.25

Reading Intervention

CGP

Fiction

The Old Photograph